20 SHAPE SUMS

Can you solve each of these shape calculations? To work out each total, replace each shape with the number of sides that it has.

1. 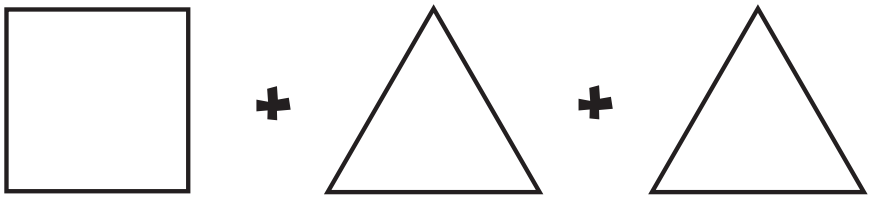

.....

2. 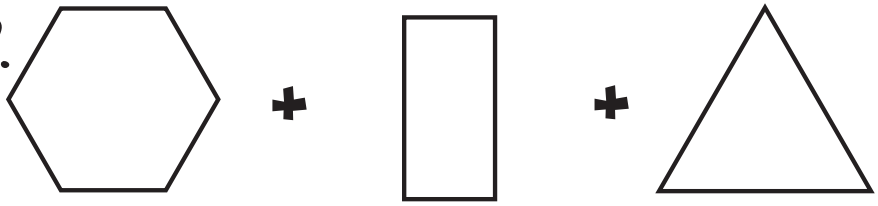

.....

3. 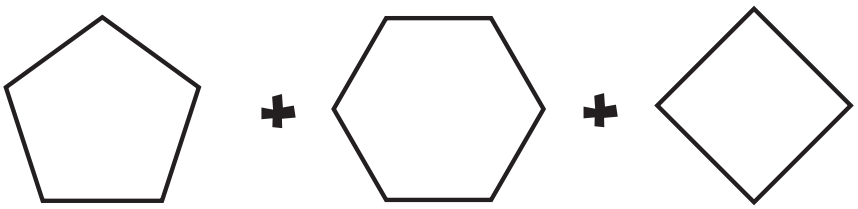

.....

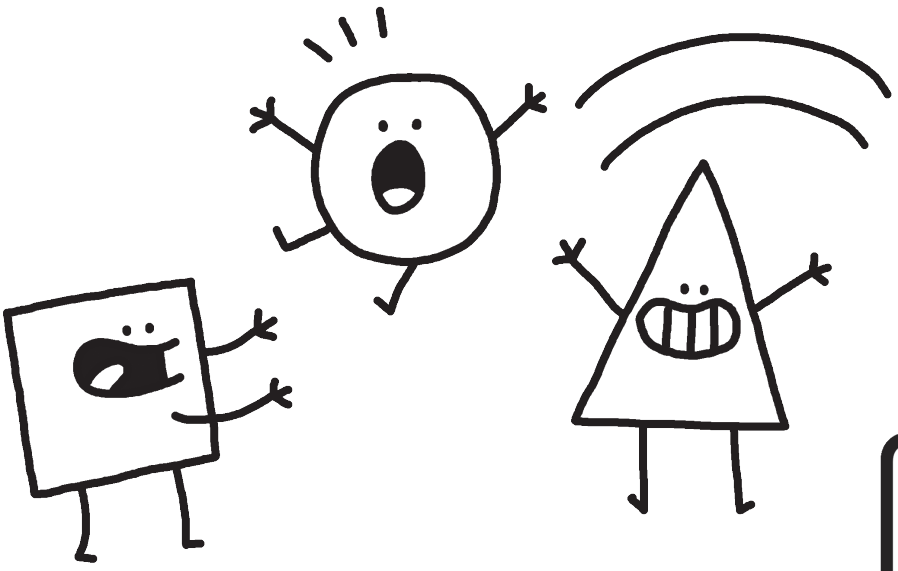

TIME

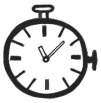

.....

1. 10, 2. 13, 3. 15